Music Theory
Worksheet No. 5
(Lesson 33)

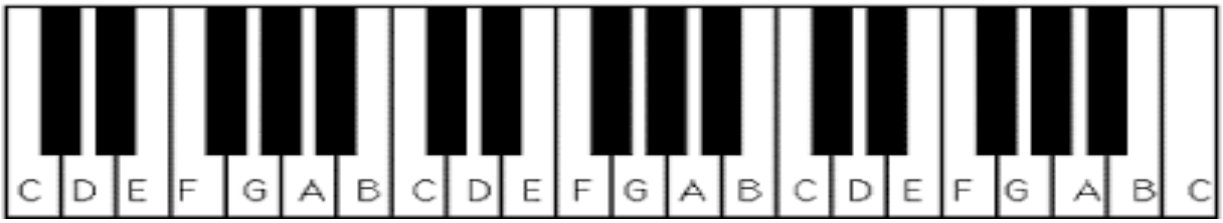

In this worksheet, use this image of a keyboard for reference. Soon we will remove the letter names, but for now we can use them.

Part 1: Counting Rhythms
For each measure, write in how we would count each measure. Use numbers for beats, ' + ' for "and", and "eh" and "ah" for 16th notes.

1.

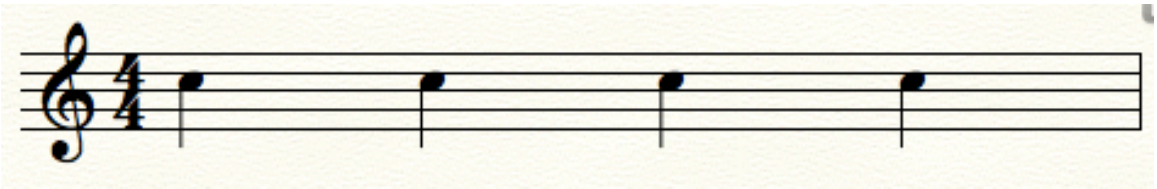

2.

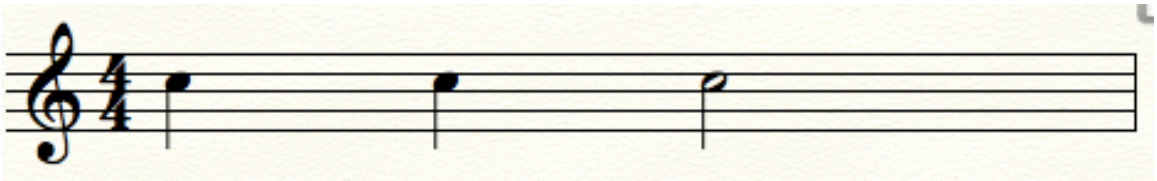

3.

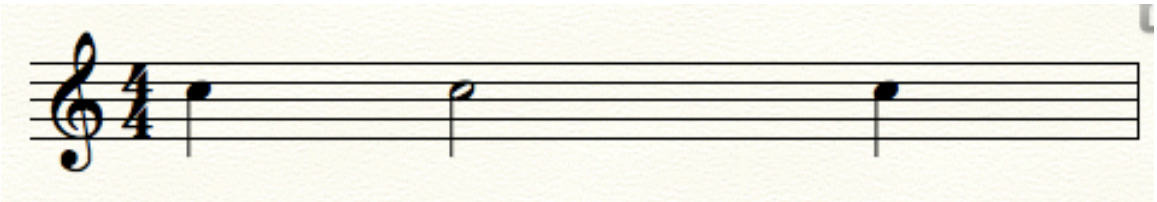

4.

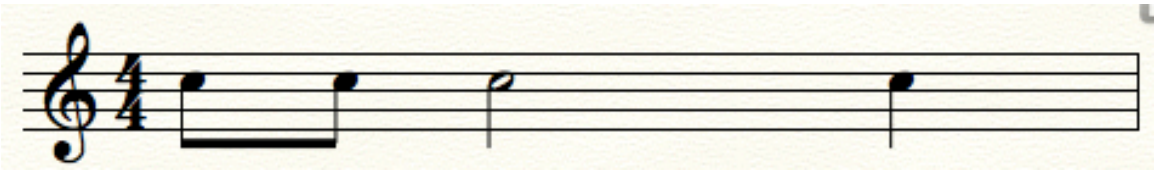

5.

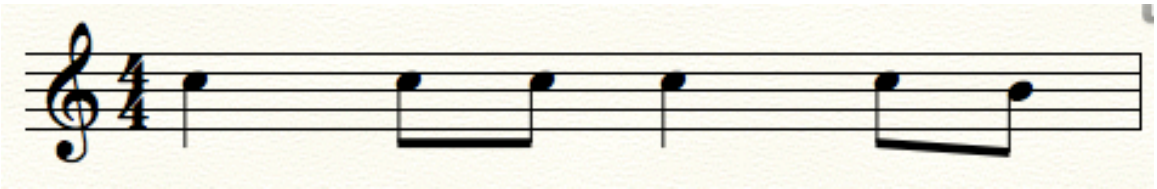

6.

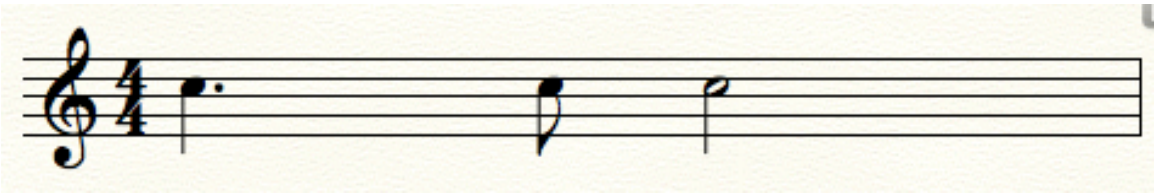

7.

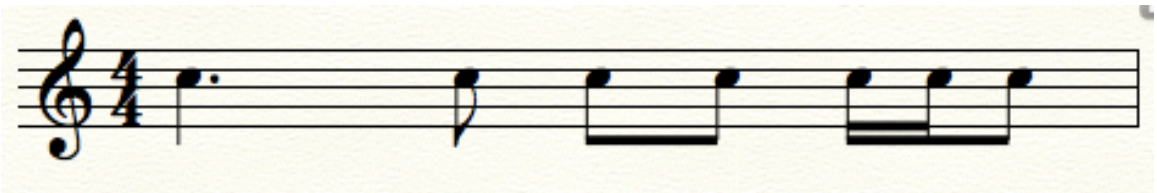

8.

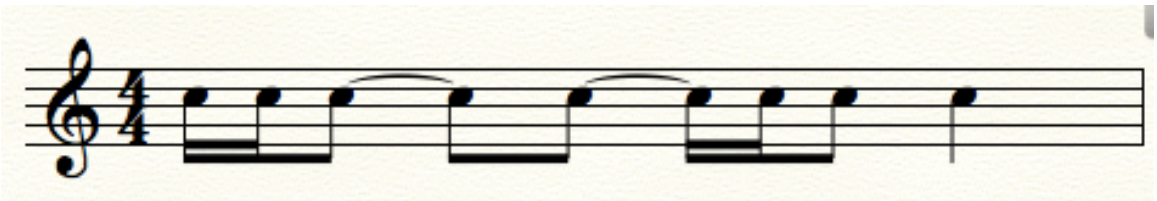

Part 2: Using Rests

The following measures are incomplete. Fill in the measure in with rests to complete it. Pay attention to the time signature.

1.

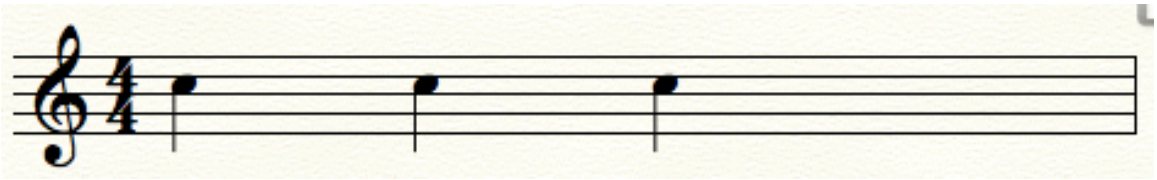

2.

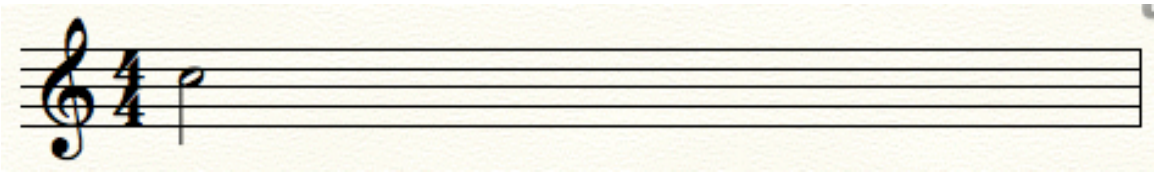

3.

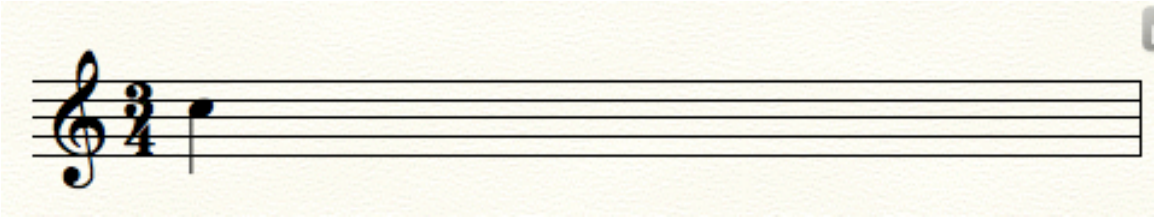

4.

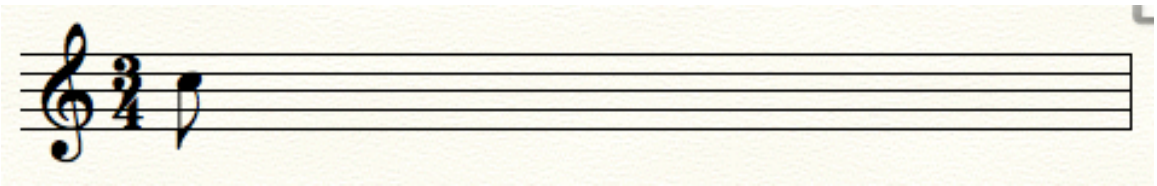

5.

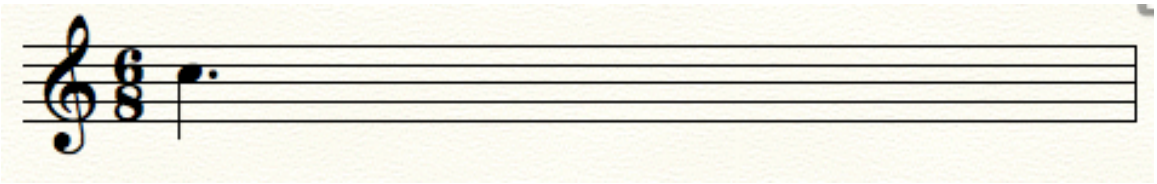

6.

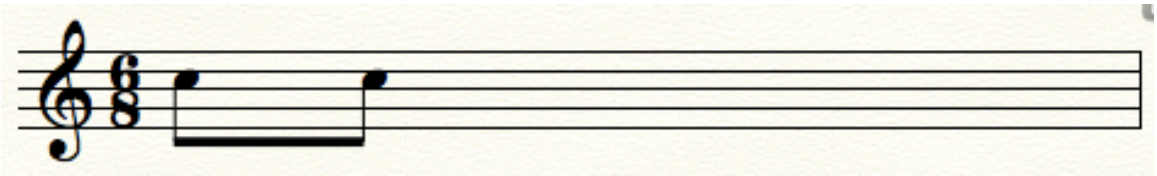

On the next pages are the answers. Try hard to think through all of your answers before you look at the correct answers!

Music Theory
Worksheet No. 5
(Lesson 33)

ANSWER KEY

Part 1: Counting Rhythms

1.

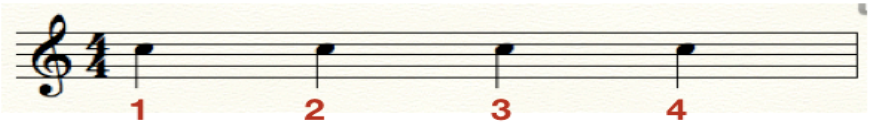

2.

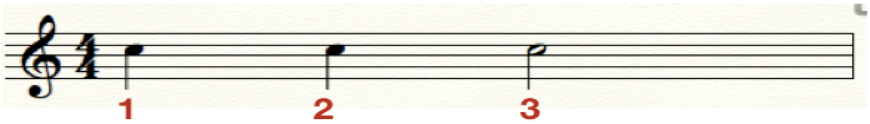

3.

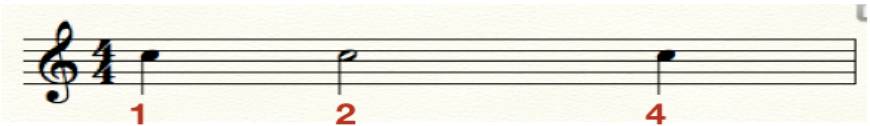

4.

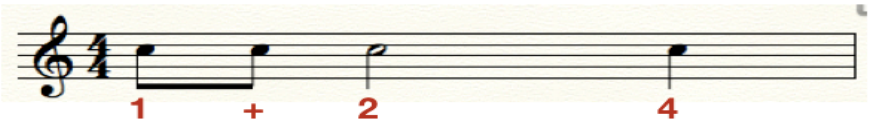

5.

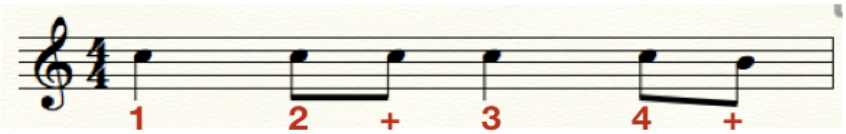

6.

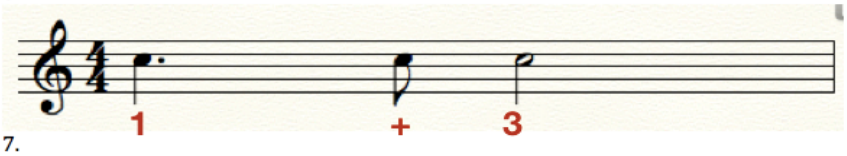

7.

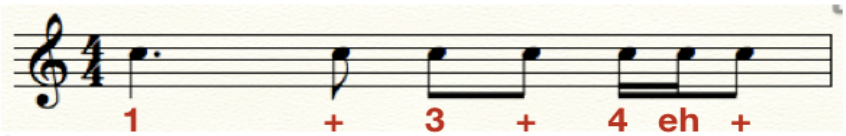

8.

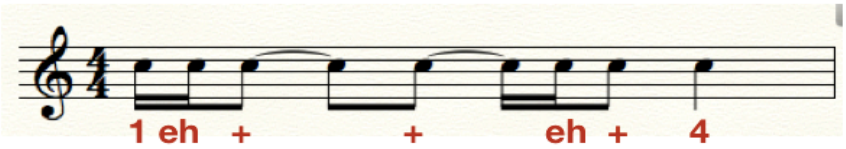

Part 2: Using Rests

Note: You could have a different answer for these and still be correct. You could order the rests in a few different ways for these.

1.

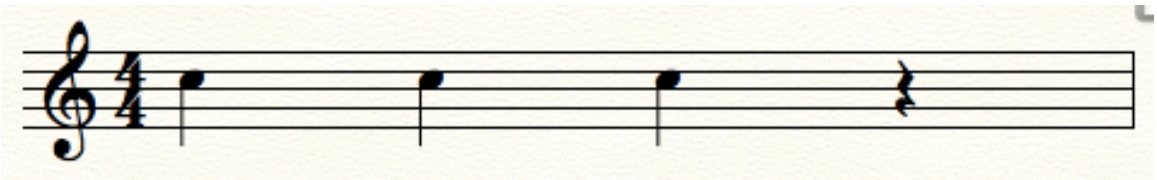

2.

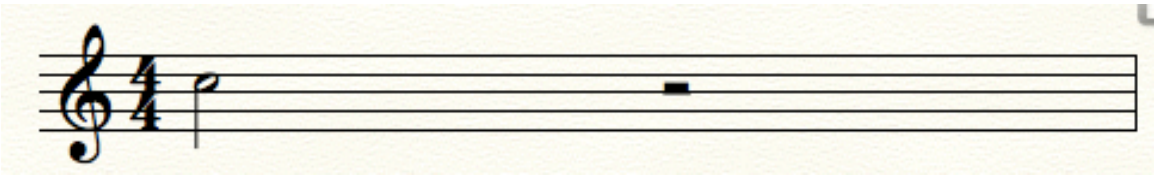

3.

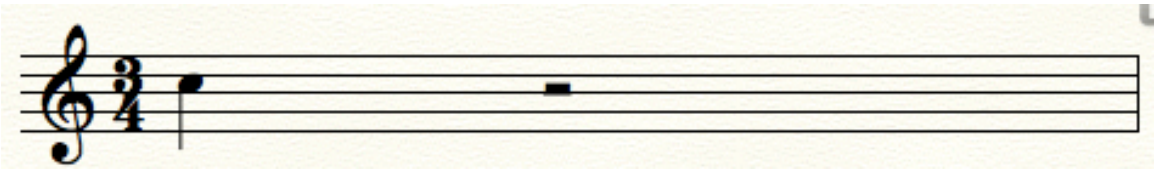

4.

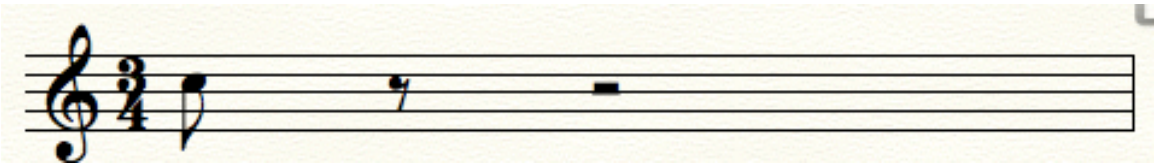

5.

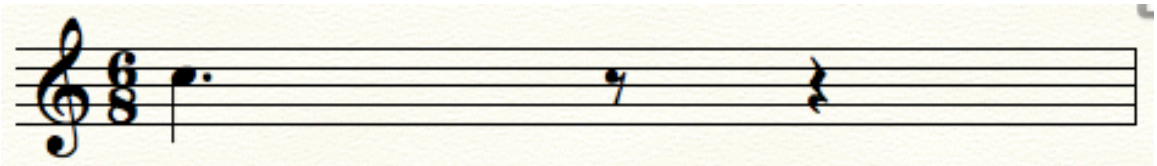

6.

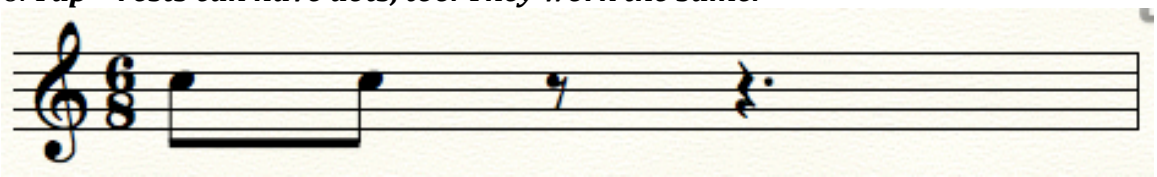

Yup – rests can have dots, too. They work the same.

Keep Going!
Don't be afraid to re-watch the videos again!