Music Theory
Worksheet No. 2
(Lesson 16)

Part 1:

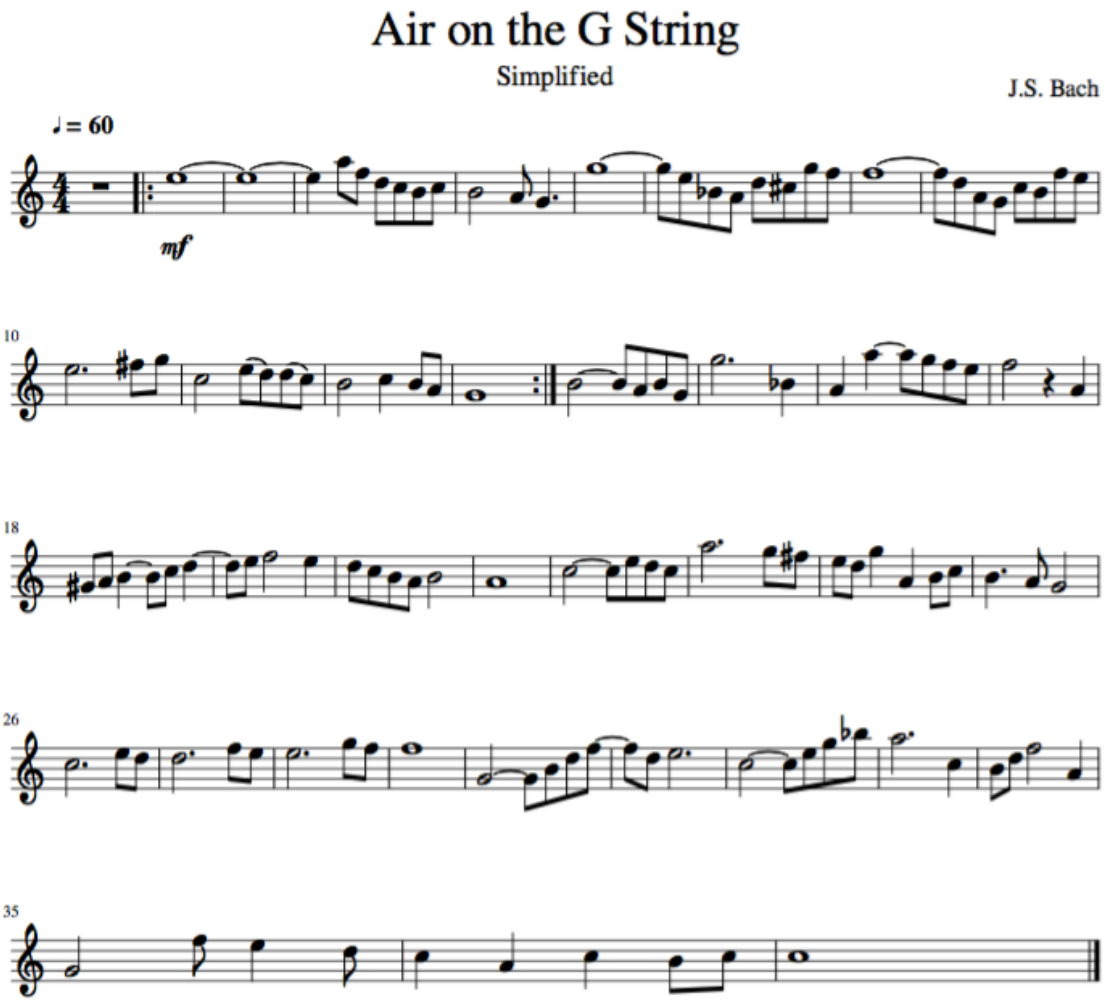

Identify the notes not in the scale.
Assuming the following piece is in C major, Circle all of the notes that are not in the C major scale.

Part 2:

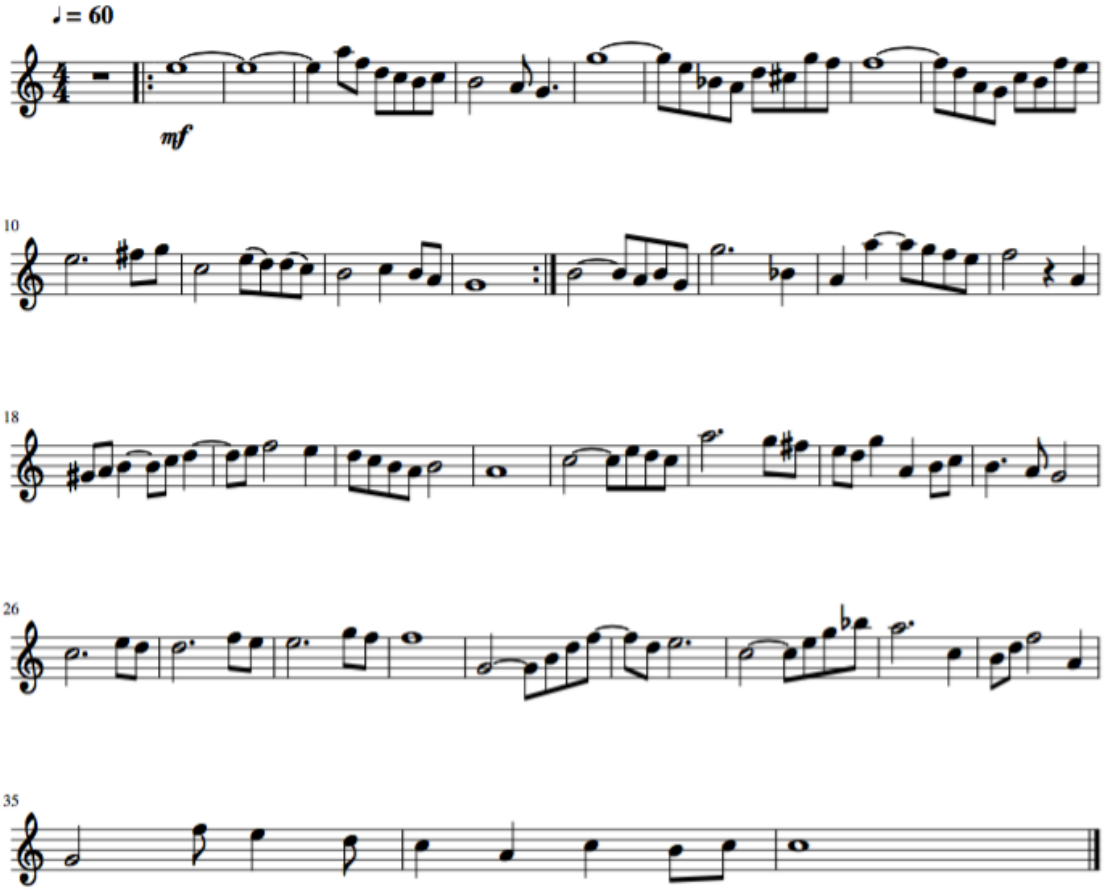

Identify the notes not in the scale.
Now assume the following piece is in **G major**. Circle all of the notes that are not in the G major scale.

Air on the G String

Simplified

J.S. Bach

On the next pages are the answers. Try hard to think through all of your answers before you look at the correct answers!

Music Theory
Worksheet No. 2
(Lesson 16)

ANSWER KEY

Part 1:

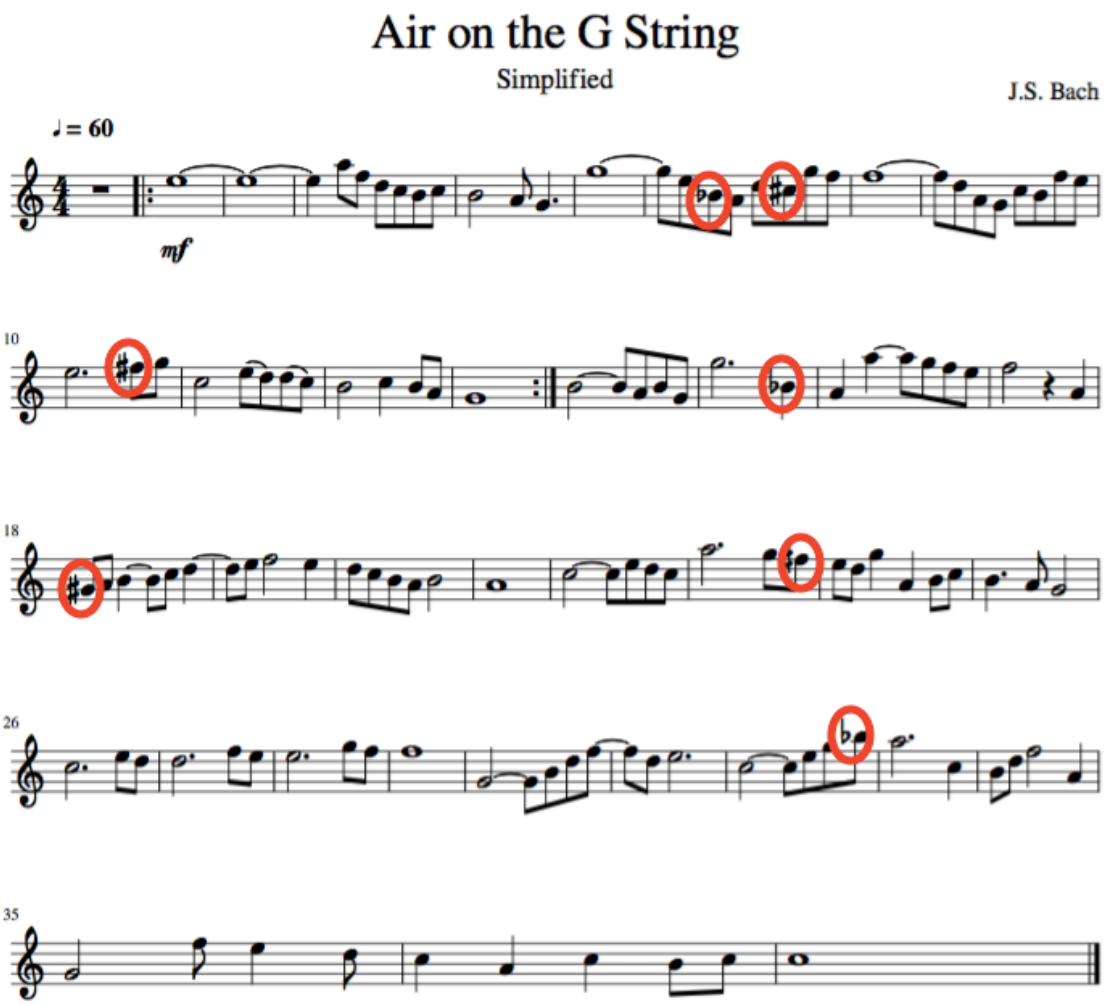

Identify the notes not in the scale.
Assuming the following piece is in C major. Circle all of the notes that are not in the scale.

Part 2:

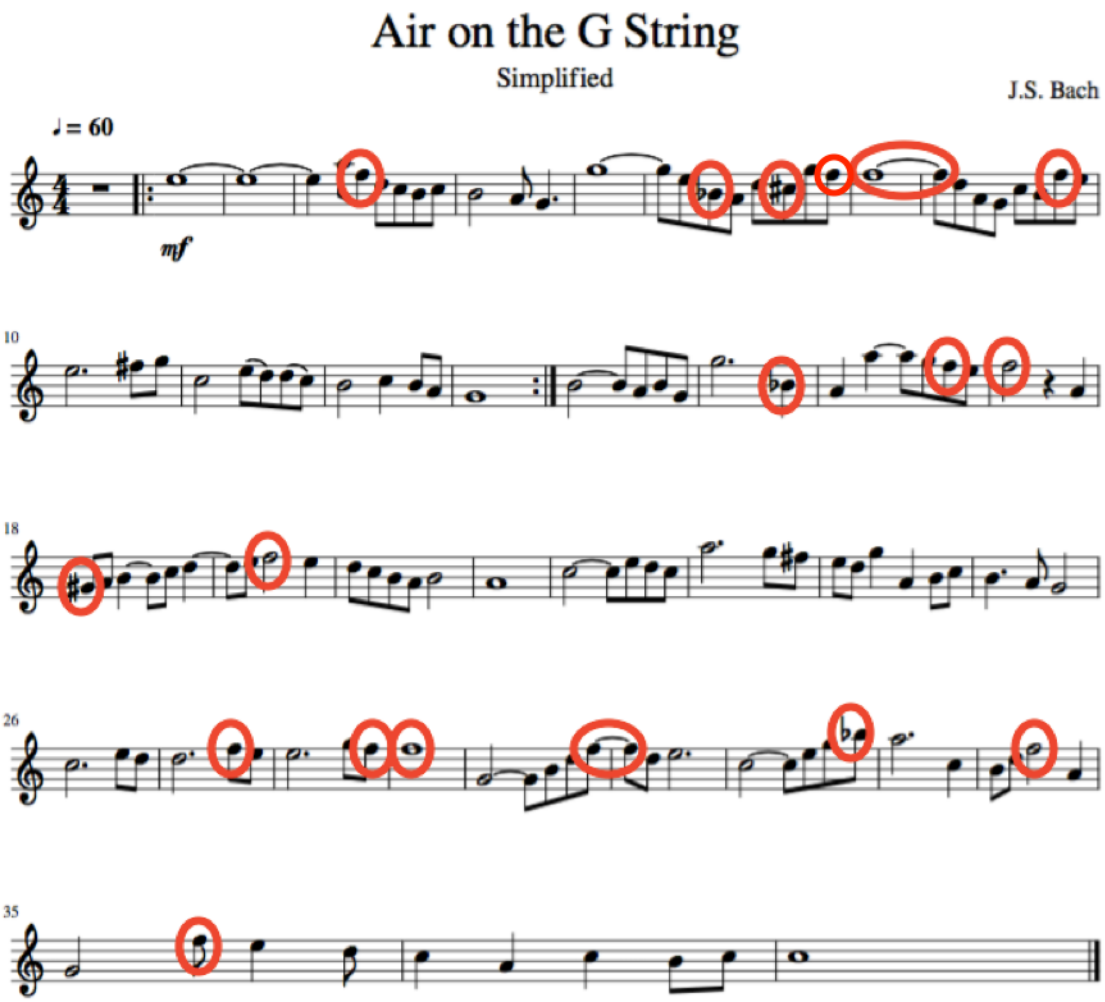

Identify the notes not in the scale.
Now assume the following piece is in **G major**. Circle all of the notes that are not in the scale.

Easy? Hard?

If that was hard, re-watch the videos again. If it was easy, keep going! It will get harder soon!